www.KVSangathan.info

KVS PGT/TGT/PRT 2016 Previous Year Paper with Answers

Directions for 1 to 3: Each of the following sentences has been divided into four parts viz. (1), (2), (3) and (4). There is an error in one of the parts. Identify the part which has the error.

1. *Whole the/ Country applauded/ the courage of the/ armed forces.*
(1) (2) (3) (4)

2. *This custom/ has been prevalent/ in India/ since immemorial time.*
(1) (2) (3) (4)

3. *The Climate/ of Pune/ is more pleasant/ than Delhi*
(1) (2) (3) (4)

Directions for 4 and 5: From each group of words chose the one which can be substituted for the given definition.

4. Introductory part of a literary work:

(1) Introduction

(2) Preface

(3) Preliminary

(4) Prologue

5. A person who abstain completely from alcoholic drinks:

(1) Ascetic

(2) Abstainer

(3) Teetotaller

(4) Saint

Directions for 6 and 7: From the group of words which follows each sentence, choose the word which is opposite in meaning to the underlined word.

6. Religion teaches us not to run after the transient pleasures of the world.

(1) Unethical

(2) Permanent

(3) Sinful

KVSangathan.info

(4) Unnatural

7. There has always been a feeling of rancour between the two leaders:
(1) Suspicion

(2) Rivalry

(3) Competition

(4) Friendliness

Directions for 8 and 9: Each of the following idioms/phrases is followed by four alternatives. Choose the one which best expresses its meaning.
8. A red – letter day
(1) A day memorable for some joyful event.

(2) A day on which something dangerous took place

(3) A day on which one fails in an enterprise

(4) A day on which one meets one's old friends

9. To show the white feather
(1) To act gracefully

(2) To assume airs

(3) To be fashionable

(4) To show signs of cowardice

Directions for 10 and 11: Complete each sentence given below with the appropriate alternative from those that follow.
10. He never takes sides, and always remains _____.
(1) Impartial

(2) Unbiased

(3) Prejudiced

(4) Candid

11. He is generally afraid as he lives in the world of _____.
(1) Hallucination

(2) Allusion

(3) Illusions

(4) Conclusions

kvsangathan.info

Directions for 12 and 13: Choose the word which best expresses the meaning of the underlined word in each of the given sentences.

12. The film began with an eerie scene.

(1) Strange

(2) Dangerous

(3) Thrilling

(4) Wonderful

13. War is not the only inevitable means to decide a long-standing dispute.

(1) Improbable

(2) Indefinite

(3) Imminent

(4) Unavoidable

Directions for 14 and 15: In each of the following groups of words only one word has been correctly spelt. Identify the correct one.

14.

(1) Pathetic

(2) Pethatic

(3) Pathatic

(4) Pathtic

15.

(1) Dicieve

(2) Deceive

(3) Decieve

(4) Diceive

16. निम्नलिखित वाक्य में रिक्त स्थान की पूर्ति उचित मुहावरा चुनकर कीजिए।

'किसी के सामने ..... मेरी आदत नहीं है।'

(1) खिल्ली उडाला।

(2) हाथ फैलाना

(3) दाँत पिसना।

(4) खयाली पुलाव पकाना

KVSangathan.info

17. स्वागत का सही संधि - विच्छेद कीजिए :

(1) सु + वागत

(2) स्व + आगत

(3) स्वा + आगत

(4) सु + आगत

18. 'मदोन्मत' शब्द में निम्नलिखित में से कौन-सा समास है? उसे चुनिए :

(1) तत्पुरुषः

(2) अव्ययीभाव-

(3) कर्मधारय।

(4) द्विगु

19. 'आवश्यकता से अधिक धन का संचयन करना' इस वाक्य के लिए सही शब्द का चयन कीजिए :

(1) इन्द्रिय निग्रह,

(2) अपरिग्रह

(3) संग्रह

(4) परिग्रह.

20. इनमें से अशुद्ध वर्तनी का विकल्प चुनिए:

(1) वैदेही

(2) उज्ज्वल

(3) स्वयंवर

(4) परीक्षा

21. 'राधा ने खाना पकाया' इस वाक्य में कौन सा काल है? उसे चुनिए :

(1) सामान्यभूत-

(2) अपूर्णभूत

KVsangathan.info

(3) पूर्णभूत।

(4) संदिग्धभूत

22. 'बिल्ली छत पर बैठी है।' इस वाक्य में रेखांकित पद में कौन-सा कारक है? निम्नलिखित विकल्पों में चयन कीजिए :

(1) सम्बोधन कारक

(2) कर्ताकारक।

(3) अपादान कारक

(4) अभिकरण कारक.

23. दो निर्दिष्ट अक्षरों के पास - पास आने के कारण उनके मेल से जो विकार होता है, उसे क्या कहते हैं? चिन्हित कीजिए :

(1) संयुक्त क्रिया

(2) समास

(3) कारक

(4) संधि

24. 'पतंग उड़ रही हैं। इस वाक्य में 'उड़ रही' क्रिया किस प्रकार की है?

(1) प्रेरणार्थक क्रिया

(2) सकर्मक,

(3) अकर्मक

(4) समापिका

25. निम्नलिखित विकल्पों में से एक शब्द 'पहाड़' का पर्यायवाची नहीं है, उसे छाँटिए :

(3) शैलजा -

(2) शैल

(3) भूधर|

(4) अचल

KVSangathan.info

26. 'गँवार' शब्द में प्रयुक्त प्रत्यय का चयन कीजिए :

(1) आप

(2) इया

(3) आर

(4) अनीय

27. निम्नलिखित विकल्पों में से उस विकल्प को छाँटिए जिसमें केवल विशेषण शब्द हो :

(1) गोरा पतला, वह

(2) सूक्ष्म, भारत, यमुना

(3) काला, ऊँचा, सुन्दर

(4) लड़का, सूर्य, हम

28. निम्नलिखित विकल्पों में से स्त्रीलिंग शब्द चुनिए ।

(1) शील

(2) वज्र

(3) वसन्त

(4) भगदड़

29. 'आपत्ति' शब्द का विपरीतार्थक शब्द निम्नांकित विकल्पों में चुनिए ।

(1) अनापत्ति

(2) तटस्थता

(3) सम्मति

(4) उदासीनता,

30. 'उज्जयिनी' में कौन सा उपसर्ग है? निम्नलिखित विकल्पों में से छाँटिए :

(1) उत्

(2) उप

(3) अप

KVSangathan.info

(4) अपि

31. Which State will become the first Indian state to link exams with Adhar Card?
(1) Odisha

(2) Kerala

(3) Goa

(4) Bihar

32. Which one of the following has recommended the creation of the office of 'Lokpal'?
(1) Inter-State Council

(2) National Police Commission

(3) States Reorganisation Commission

(4) Administrative Reforms Commission

33. Match each of the following Nobel Prize Winners of 2016 with the discipline in which they have received the prize.

Names		Discipline	
(a)	David Thouless, Duncan Haldane and Michael kosterltiz	(i)	Medicine
(b)	Yoshonori Ohsumi	(ii)	Economics
(c)	Bernard Feringa, Jean-Pierre and Fraser Stoddart	(iii)	Physics
(d)	Oliver Hart and Bengt Holstorm	(iv)	Chemsitry

	(a)	(b)	(c)	(d)
(1)	(iii)	(i)	(iv)	(ii)
(2)	(ii)	(i)	(iii)	(iv)
(3)	(iv)	(iii)	(i)	(ii)
(4)	(iii)	(iv)	(ii)	(i)

34. Who has been awarded the V. Shantaram life-time achievement award at Mumbai International Film Festival, Mumbai (2016)?
(1) Kabir Bedi

(2) Manoj Kumar

(3) Ashutosh Gowariker

KVSangathan.info

(4) Naresh Bedi

35. The Kalinga Prize is given by which of the following?
(1) Government of Odisha

(2) Biju Patnaik Foundation

(3) UNESCO

(4) Council for Science and Industrial Research

36. The Working language/s of the UNESCO is/are:
(1) English, French and Russian

(2) English Only

(3) French only

(4) English and French

37. Who has won the gold medal in Men's Single Tennis in Rio Olympics 2016?
(1) Rafal Nadal

(2) Andy Murray

(3) Novak Djokovie

(4) Del Potro

38. The Supreme Court guidelines issued in the 'Visakha Case' pertain to:
(1) Sexual harassment at workplace

(2) Domestic Violence

(3) Rape and Sexual Violence

(4) Trafficking in Women

39. Who became the youngest Grand Master in India?
(1) Parimarjan Negi

(2) Viswanath Anand

(3) Dibendu Barua

(4) R. Praggynandhaa

40. Who among the following Indian Cricketers has won the Arjuna Award in 2016?
(1) Manoj Tiwary

KVSangathan.info

(2) Robbin Uthappa

(3) Sreenath Arvind

(4) Ajinkya Rahane

41. Jawaharlal Nehru Award is given for:
(1) Social Work

(2) Government Service

(3) Literary Work

(4) International Understanding

42. Man Booker International Prize 2015 was won by:
(1) Malala Yousafzai

(2) Alice Munvo

(3) Laszlo Krasznahorkai

(4) Lydia Davis

43. In Rio Olympics 2016 which country finished at the top of the table with gold medals?
(1) Russia

(2) USA

(3) China

(4) Great Britain

44. Which one of the following is autobiography of Mary Kom?
(1) True Colours

(2) Playing It My Way

(3) Truth Always Prevails

(4) Unbreakable

45. The Paris Agreement on climate change that came into effect in November 2016 deals with:
(1) Green house gases emissions mitigation

(2) Reduction in fossil fuel usage

(3) CO_2 emissions mitigation
(4) Reduction in Uranium production

KVSangathan.info

46. From among the following which female badminton player got silver medal at Rio Olympics?
(1) Neha Pandit

(2) Saina Nehwal

(3) P.C. Thulasi

(4) P.V. Sindhu

47. Bouncing of cheques has become an offence now. What is the punishment at present for the same?
(1) Three year imprisonment

(2) Six month imprisonment

(3) One year imprisonment

(4) two year imprisonment

48. Where has the world's largest single roof top solar power plant been inaugurated recently?
(1) Jodhpur

(2) Amritsar

(3) California

(4) Spain

49. In which field did Andrew Wiles win the Abel Prize (2016)?
(1) Archaeology

(2) Maths

(3) Science and Medicine

(4) Art and Culture

50. Which state government launched the new facilities of virtual and digital classroom in ITI's on the occasion of world youth skills day?
(1) Goa

(2) Bihar

(3) Madhya Pradesh

(4) Maharashtra

Direction: In question no. **51 to 53** as statement is followed by two conclusions/course of action I and II. Decide which conclusion/course of

KVSangathan.info

action can logically be drawn, if we consider that the information given in the statement is true in all respects.

51. Statement:
To maintain law and order in country, Police department need major reforms, Present Working condition of policemen are not good.

Course of Action:
(I) More facilities like, well equipped vehicles, latest arms and ammunition, better salary should be provided to policemen.

(II) Man force at police services should be increased.

(1) If neither (I) nor (II) follows.

(2) If only (I) follows.

(3) If only (II) follows.

(4) If either (I) or (II) follows.

52. Statement:
India is a Secular Country.

Conclusions:
(I) All Indians enjoy some rights irrespective of their religion.

(II) Indian Constitution doesn't believe in religion.

(1) If neither conclusion (I) nor (II) follows.

(2) If Only Conclusion (I) follows

(3) If Only Conclusion (II) follows

(4) If both Conclusions (I) and (II) follow.

53. Statement:
Music not only entertains but also improves mental health.

Conclusions:
(I) Music is a source of entertainment.

(II) To keep yourself mentally fit you should listen to music.

(1) If neither conclusion (I) nor (II) follows.

(2) If Only Conclusion (I) follows

(3) If Only Conclusion (II) follows

(4) If both Conclusions (I) and (II) follow.

kv/sangathan.info

54. Five friends A, B, C, D and E are sitting close to each other at an equal distance. A is sitting to the North of B and C is sitting to East of D. E is sitting to the West of B and D is sitting to the South of E, then in which directions is C sitting with respect to A?
(1) West

(2) North

(3) South

(4) East

55. If the positions of the first and fifth digits (from right hand side) in the number 72103426 are interchanged, similarly the positions of second and sixth digits are interchanged and so on for third and seventh digits also, then what should be the product of the sum of first two and last two digit?
(1) 15

(2) 7

(3) 5

(4) 12

56. In a clock at 6:15 am, hour needle is in North-East direction. In which direction would be minute needle at 12:45 pm?
(1) South West

(2) North East

(3) South East

(4) North West

57. Salmaan and Aamir like Harmonium and Piano, Aamir and Akshay like Flute and Sitar, Shahrukh and Varun like Piano and Tabla but Salmaan, Akshay and Varun like Guitar?
Who likes Flute, Sitar and Guitar?

(1) Salmaan

(2) Aamir

(3) Akshay

(4) Varun

58. Identify the Diagram which best represent the classes given below:
Year, Month, Week

kvsangathan.info

(1) 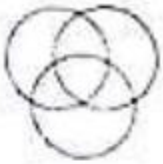

(2) 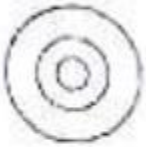

(3) 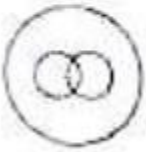

(4) 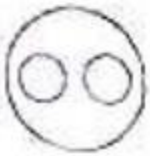

Directions: In Question no. **59 to 61** Select the related word/number/figure from the given alternatives.

59.

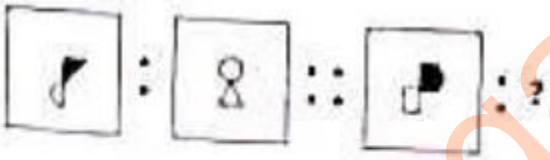

(1) 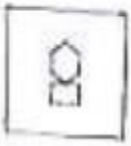

(2) 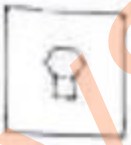

(3) 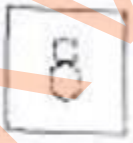

(4) 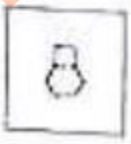

60. Andhra Pradesh : Telangana :: ? : Haryana.

(1) Punjab

(2) Himachal Pradesh

(3) Uttar Pradesh

kvsangathan.info

(4) New Delhi

61. 100 : 10 :: ? : .001
(1) 0.01

(2) 10

(3) 1

(4) 0.1

62. When is 'Human Rights Day' observed every year?
(1) December 28

(2) December 10

(3) December 8

(4) December 25

63. FIFA World Cup 2018 will be held in:
(1) Qatar

(2) France

(3) Netherlands

(4) Russia

64. Who has been selected for Bharat Ratna Randit Bhimsen Joshi Classical Music Award for 2015-16?
(1) Manohar Shukla

(2) Shiv Kumar Sharma

(3) Pandit Ram Narayan

(4) Jasraj Pandit

65. Kalinga Award is given for:
(1) Sports

(2) Art

(3) Literature

(4) Science

66. In 2016, which Island has been declared to be the largest River Island in the world?
(1) Dibru Saikhowa, Assam

kvsangathan.info

(2) Bratislava, Slovakia

(3) Majuli, Assam

(4) Csepel Island, Hungary

67. What was the position of India in terms of medal tally at the recently concluded Rio Olympics?
(1) 67th
(2) 48th
(3) 51st
(4) 70th

68. The 2020 Summer Olympics will be held in:
(1) Seoul

(2) London

(3) Tokyo

(4) Doha

69. Currently how many member countries are there in the UN?
(1) 197

(2) 190

(3) 193

(4) 196

70. Which among the Following novels won the Pulitzer Prize for fiction in 2016?
(1) To kill a Mockingbird

(2) The road

(3) The Sympathizer

(4) The Old Man and The Sea

71. The Largest exporter of cotton textiles in the world is:
(1) Japan

(2) USA

(3) China

(4) India

Direction: In question no. **72 to 74** chooses the correct alternative from the given ones that will complete the number/letters/figure series.
72.

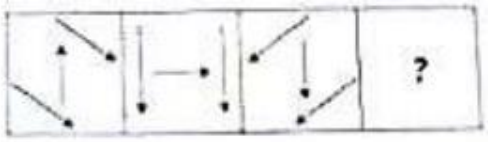

KVSangathan.info

(1) 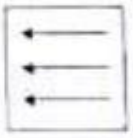

(2) 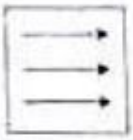

(3) 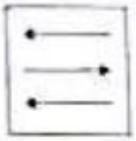

(4) 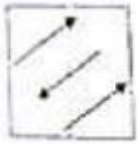

73. 2, 3, 14, 29, 50, ...?....
(1) 72

(2) 75

(3) 77

(4) 69

74. ABDG, CDFL, EFHK, GHJM?
(1) JKMP

(2) IKMP

(3) IJLO

(4) IJLN

75. After starting from her school, Sheela walked 2 Km towards East, then turns towards her left and walked 2 Km more. She took left turn again and walked for 2 Km. Now, in which direction is she standing from her school and at what distance?
(1) 2 Km, South

(2) 4 Km, North

(3) 4 Km, East

(4) 2 Km, North

76. If 'S'denotes '+', 'D' denotes '-', 'P' denotes 'X' and 'Q' denotes '+' then the value of following equation is:

KVSangathan.info

5P6Q1558D5=?

(1) 10

(2) 4

(3) 5

(4) 6

77. In a class of 45 students Reema Secured 12th rank in the class but her best friend Sona secured three ranks below her. What is the rank of Sona in class from below?

(1) 33

(2) 30

(3) 31

(4) 28

78.

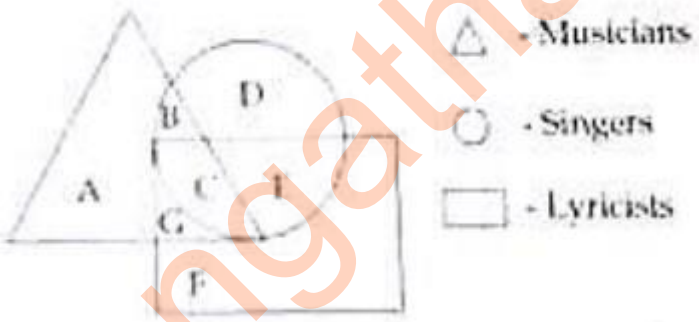

Study the following diagram carefully:

Which regions of the diagram don't show any lyricists?

(1) ACE

(2) ABC

(3) ABD

(4) ACD

79.

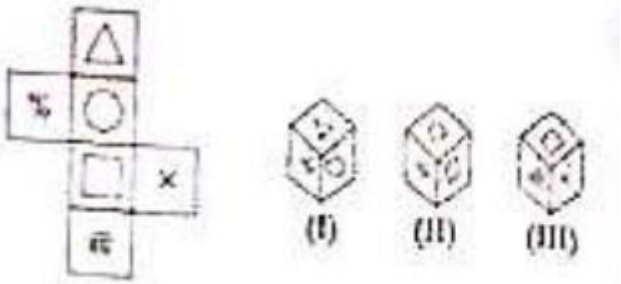

Which of the three cubes given below can be created by folding the given design?

KVSangathan.info

(1) All (I), (II) and (III) can be formed.

(2) Only (I) can be formed.

(3) Only (II) and (III) can be formed

(4) Only (III) can be formed

80.

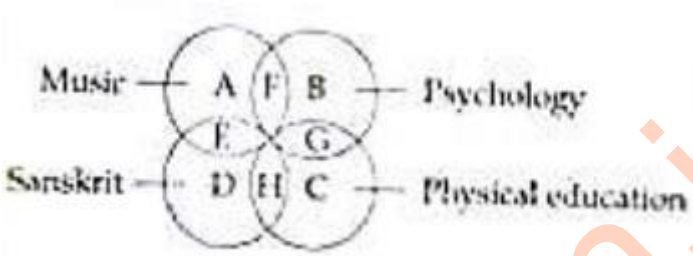

The diagram given below represents the students who study Physical Education, Music, Sanskrit and Psychology. Study the diagram and identify the region which represents students who study Psychology as well as Music but not Sanskrit and Physical Education.

(1) A + B + F + E

(2) F

(3) A + B

(4) A + F + B

81. If in a certain code language MUSICIAN is written as OSUGEGCL then how can DIRECTOR be written in that Code?

(1) FGTCERQP

(2) FKTGEVQT

(3) FGTGEUQT

(4) FGUDERQP

82. In certain code language MUSIC is written as △✡◪ + % SITAR is written as ◪+@▽◕. How will ARTIST be written in same code language?

(1) ▽◕@+◪@

(2) △◕@◪+@

(3) ▽◪@◕+@

(4) △◕@+◪@

KVSangathan.info

83. Select the correct combination of numbers to form a meaningful word.

G	E	S	N	I	R
1	2	3	4	5	6

(1) 365421

(2) 325146

(3) 354126

(4) 452631

Direction: In question no. **84 and 85** select the one word which is different from the other than alternatives.

84.

(1) Football

(2) Cricket

(3) Hockey

(4) Volleyball

85.

(1) Newspaper

(2) E-mail

(3) Telephone

(4) Mobile phone

86. Select the correct combination mathematical signs to replace * Signs and to balance the following equation:

9 * 3 * 6 = 24 * 12

(1) X + +

(2) - + -

(3) + - -

(4) + + -

87. Which of the following symbols should be placed in the blank spaces respectively (in the same order from left to right) in order to complete the given statement in a manner that make the conclusions F > T and U < E definitely true?

Statement: F_L_U_T_E

KVSangathan.info

(1) > = = <

(2) <= = >

(3) > = = >

(4) < = = <

88. From the given alternatives select the word which cannot be formed by using the letters in the given word.

MASTERMIND

(1) STAND

(2) SAINT

(3) SISTER

(4) SATIN

89. Pointing to a boy, a man said. "His mother is only daughter of my father." How is that man related to the boy's mother?

(1) Son

(2) Husband

(3) Father

(4) Brother

90. In a certain code language, 'De Va ni' means 'music is life', 'ni ko va' means 'life is beautiful', 'va su te' means ' live long life'. Which of the following means 'beautiful'?

(1) De

(2) ni

(3) ko

(4) Va

Answer Key:

Q. No.	Ans.	Q. No.	Ans.
1	1	**46**	4
2	4	**47**	4
3	4	**48**	2
4	4	**49**	2
5	3	**50**	4
6	2	**51**	2

KVSangathan.info

7	4	**52**	2
8	1	**53**	4
9	4	**54**	3
10	1	**55**	2
11	1	**56**	3
12	1	**57**	3
13	4	**58**	2
14	1	**59**	4
15	2	**60**	1
16	2	**61**	1
17	4	**62**	2
18	1	**63**	4
19	4	**64**	3
20	2	**65**	4
21	1	**66**	3
22	4	**67**	1
23	4	**68**	3
24	3	**69**	3
25	1	**70**	3
26	3	**71**	4
27	3	**72**	1
28	4	**73**	3
29	1	**74**	3
30	1	**75**	4
31	4	**76**	3
32	4	**77**	3
33	1	**78**	3
34	4	**79**	1
35	3	**80**	2
36	4	**81**	1
37	2	**82**	1
38	1	**83**	3
39	1	**84**	2
40	4	**85**	1
41	4	**86**	2

KVSangathan.info

42	3	**87**	1
43	2	**88**	3
44	4	**89**	4
45	1	**90**	3

KVSangathan.info